6–10 Final Progress Check

1 Write the letter.

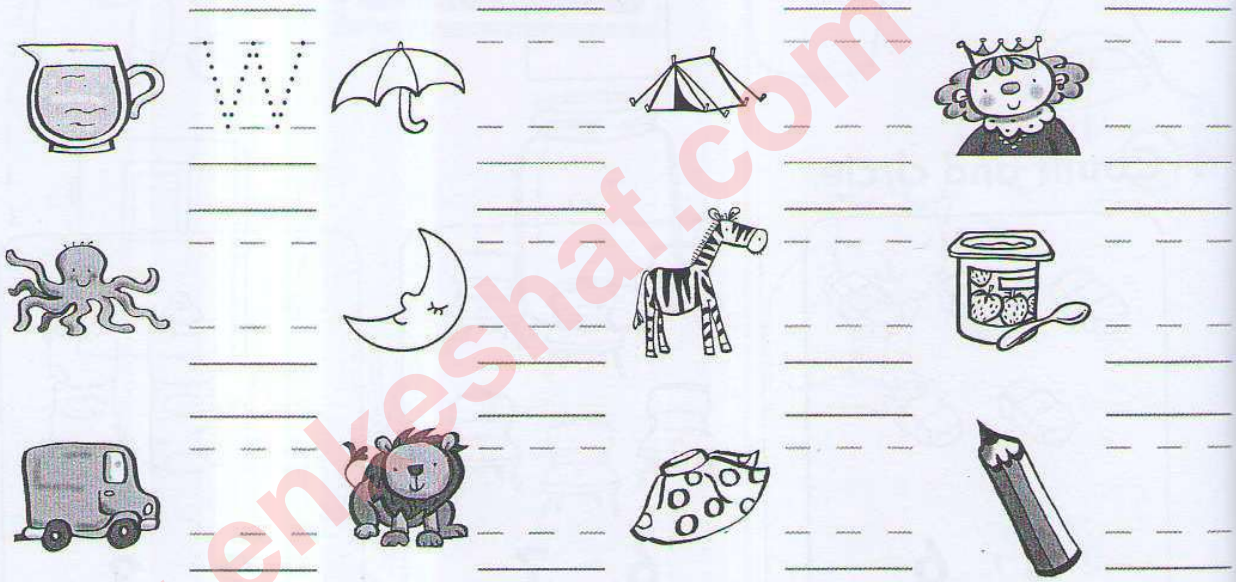

l m o p q s t u v w y z

2 Say and group.

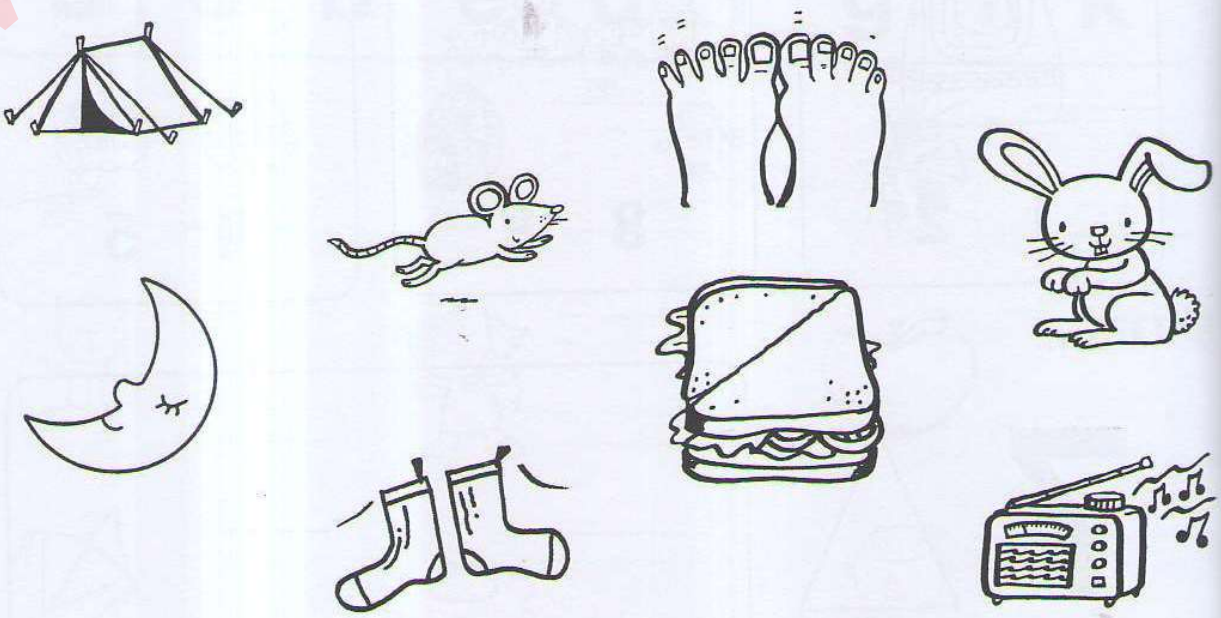

www.enkeshaf.com

Photocopiable © Oxford University Press

3 Write the numbers in order.

12 11 13 15 14
16 18 20 19 17

11 _____ _____ _____ 15
_____ _____ _____ _____ 20
_____ _____ _____ _____

4 Count, match, and write.

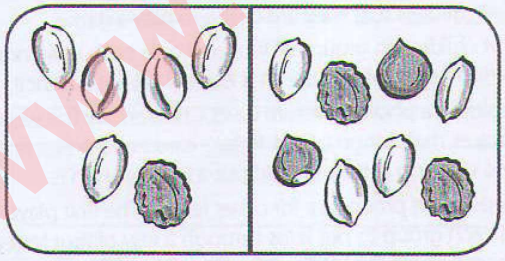

6 + 6 = ☐

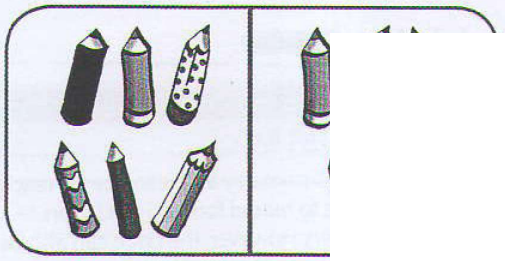

6 + 8 = ☐

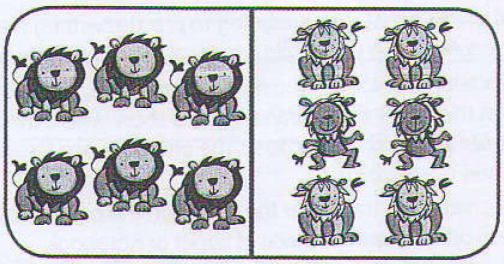

6 + 5 = ☐

www.enkeshaf.com